Paper Reference 9MA0/02
Pearson Edexcel
Level 3 GCE

Mathematics
Advanced
PAPER 2: Pure Mathematics 2

Tuesday 13 June 2023 – Afternoon

Diagram Booklet

In the boxes below, write your name, centre number and candidate number.

Surname					
Other names					
Centre Number					
Candidate Number					

V72805A

Pearson

INSTRUCTIONS

THIS DIAGRAM BOOKLET MUST BE RETURNED WITH THE ANSWER BOOKLET AT THE END OF THE EXAMINATION.

Contents

Page	
4	Question 11 – Diagram 1
5	Question 11 – Diagram 2
6	Question 11 – Diagram 3
7	Question 12

Question 11

Diagram 1 – 3D View

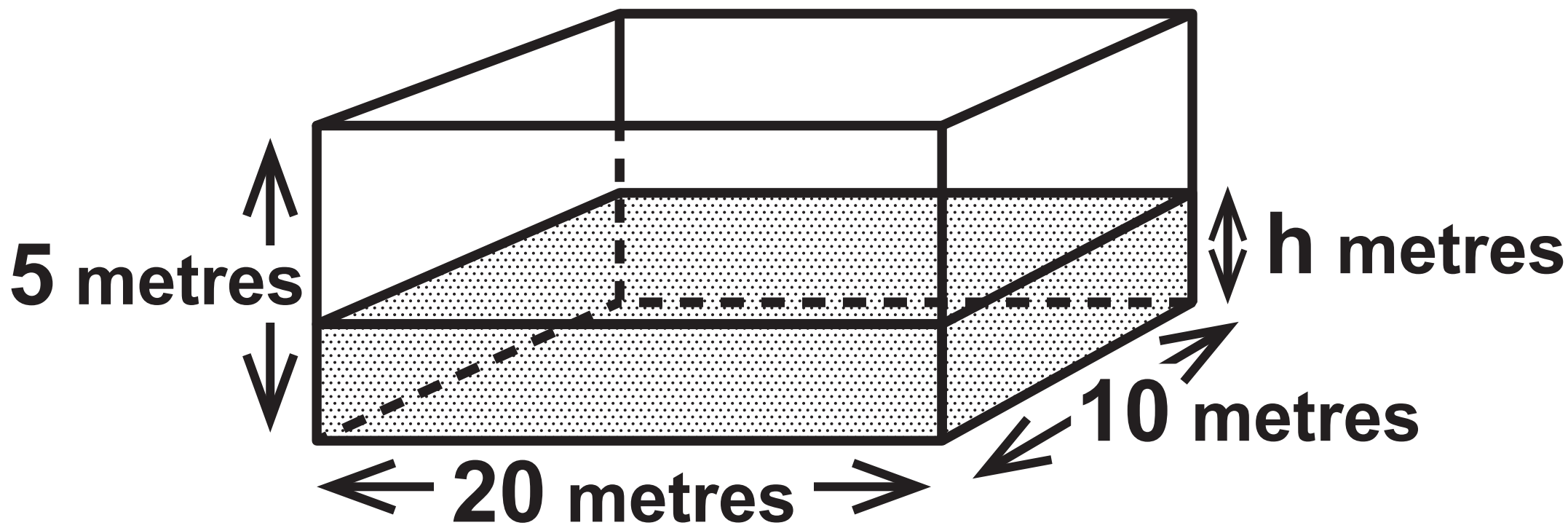

Question 11

Diagram 2 – Front View

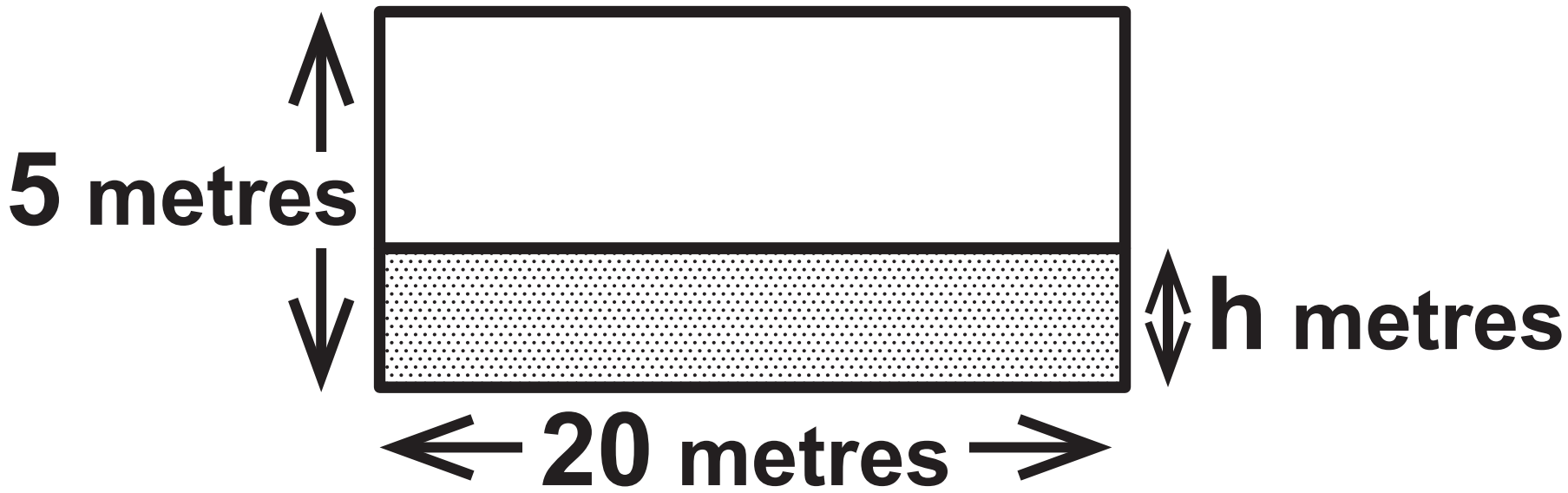

Question 11

Diagram 3 – Side View

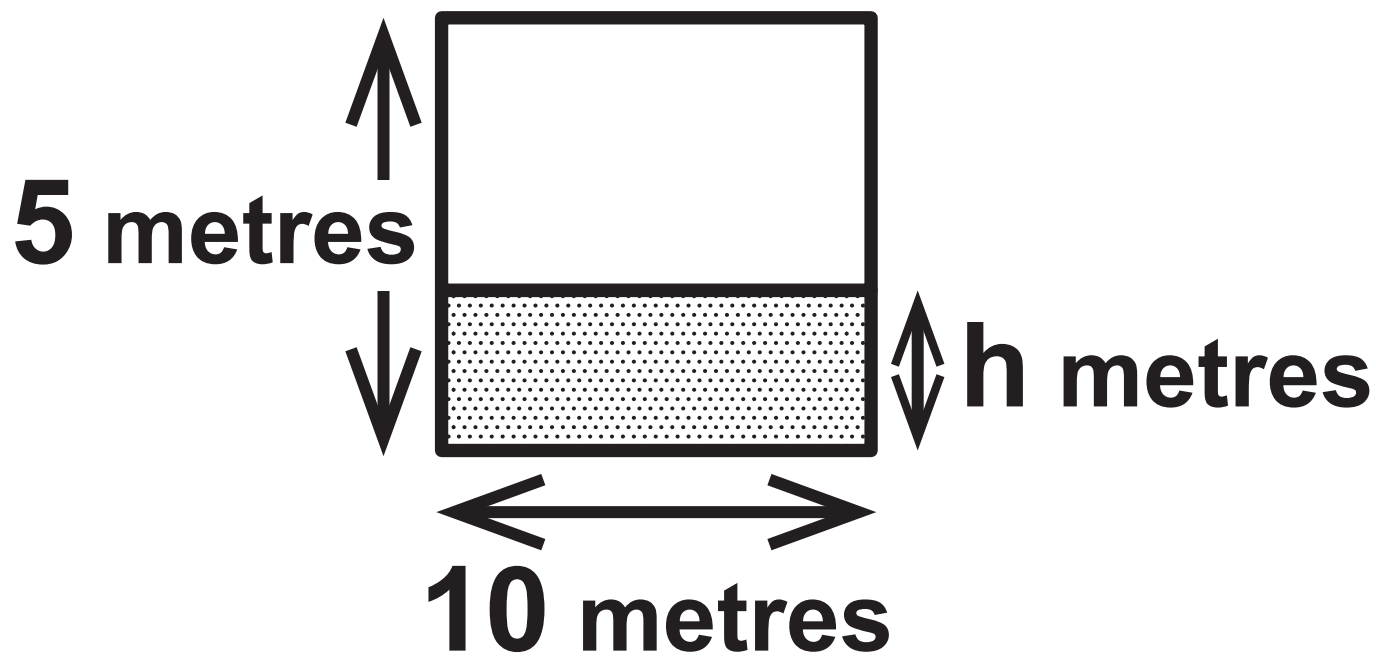

Question 12

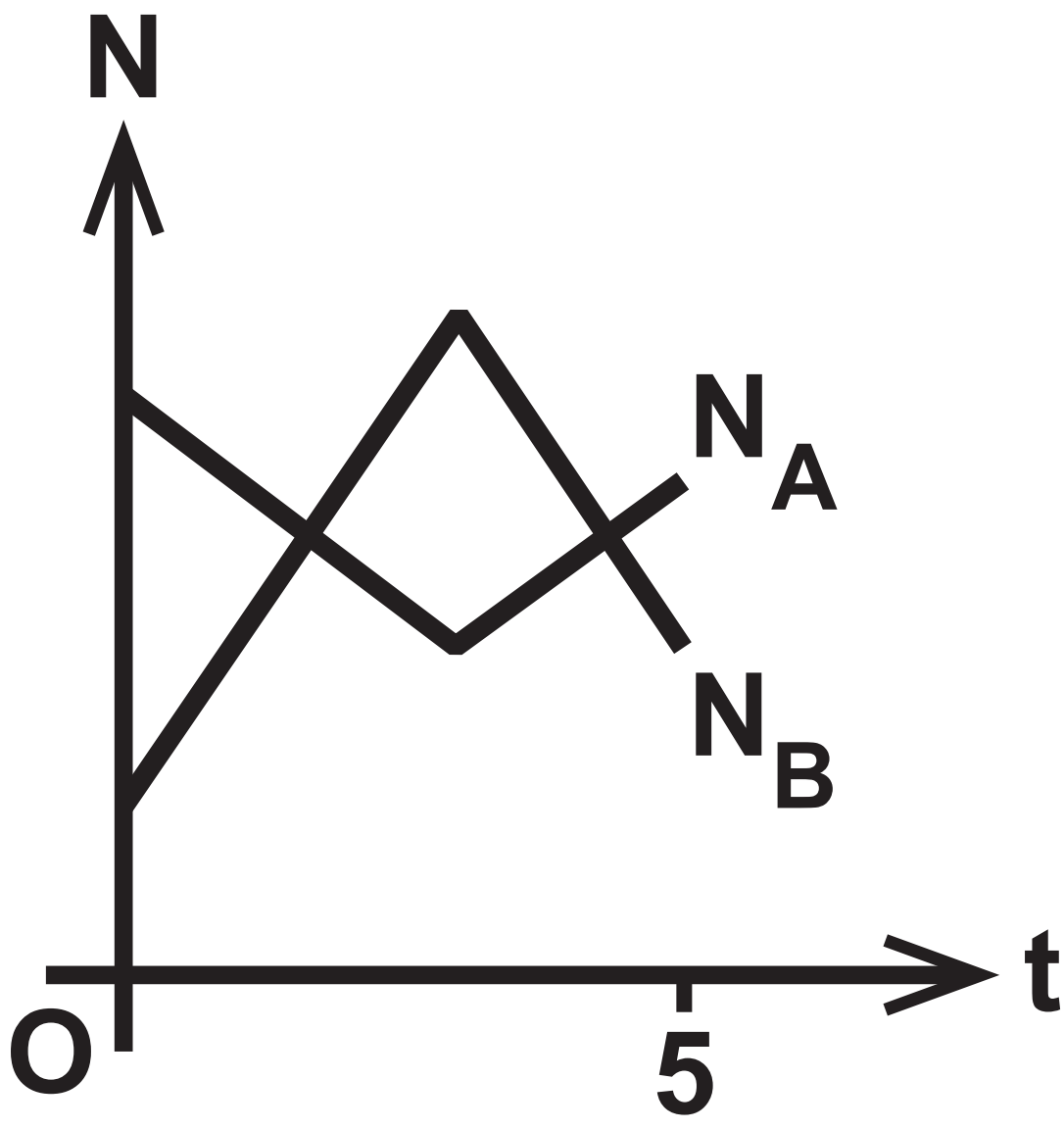